NAME _____ DATE _____

CAMPARING THE NUMBERS

Count the objects and fill in the number bond and place value chart. Complete the sentences to add the tens and ones.

1) 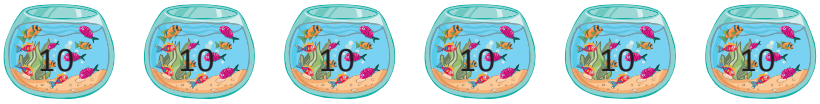

6 x 10 = 60

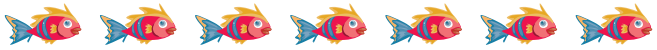

7 x 1 = 7

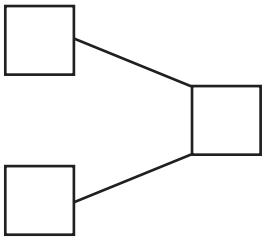

60 + 7 = ____.

How much 67 is more than 60 ? Ans: ____.

---

2) 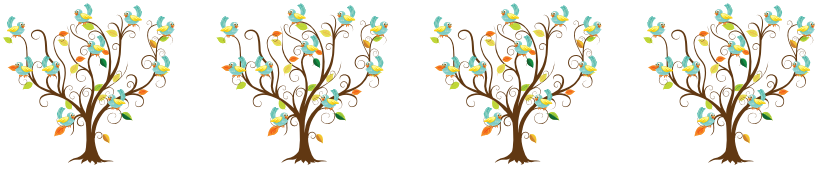

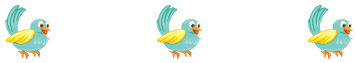

4 x 10 = 40

3 x 1 = 3

Tens	Ones

40 + 3 = ____.

How much 43 is more than 40 ? Ans: ____.

---

3) 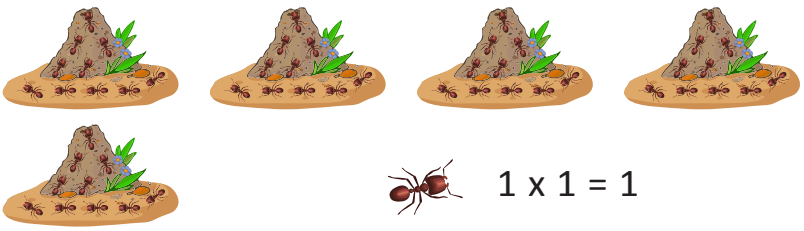

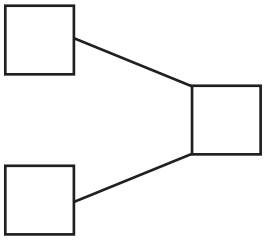

5 x 10 = 50

1 x 1 = 1

50 + 1 = ____.

How much 51 is more than 50 ? Ans: ____.

---

4) 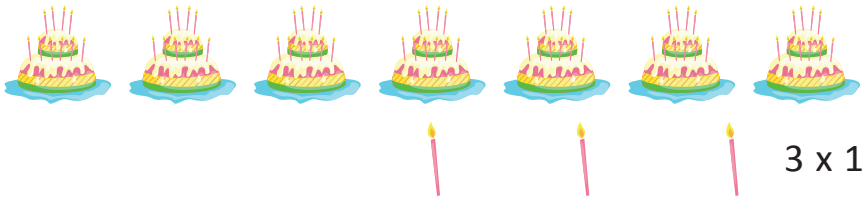

7 x 10 = 70

3 x 1 = 3

Tens	Ones

70 + 3 = ____.

How much 73 is more than 70 ? Ans: ____.

edubuzzkids.com © 2013. All Rights Reserved.